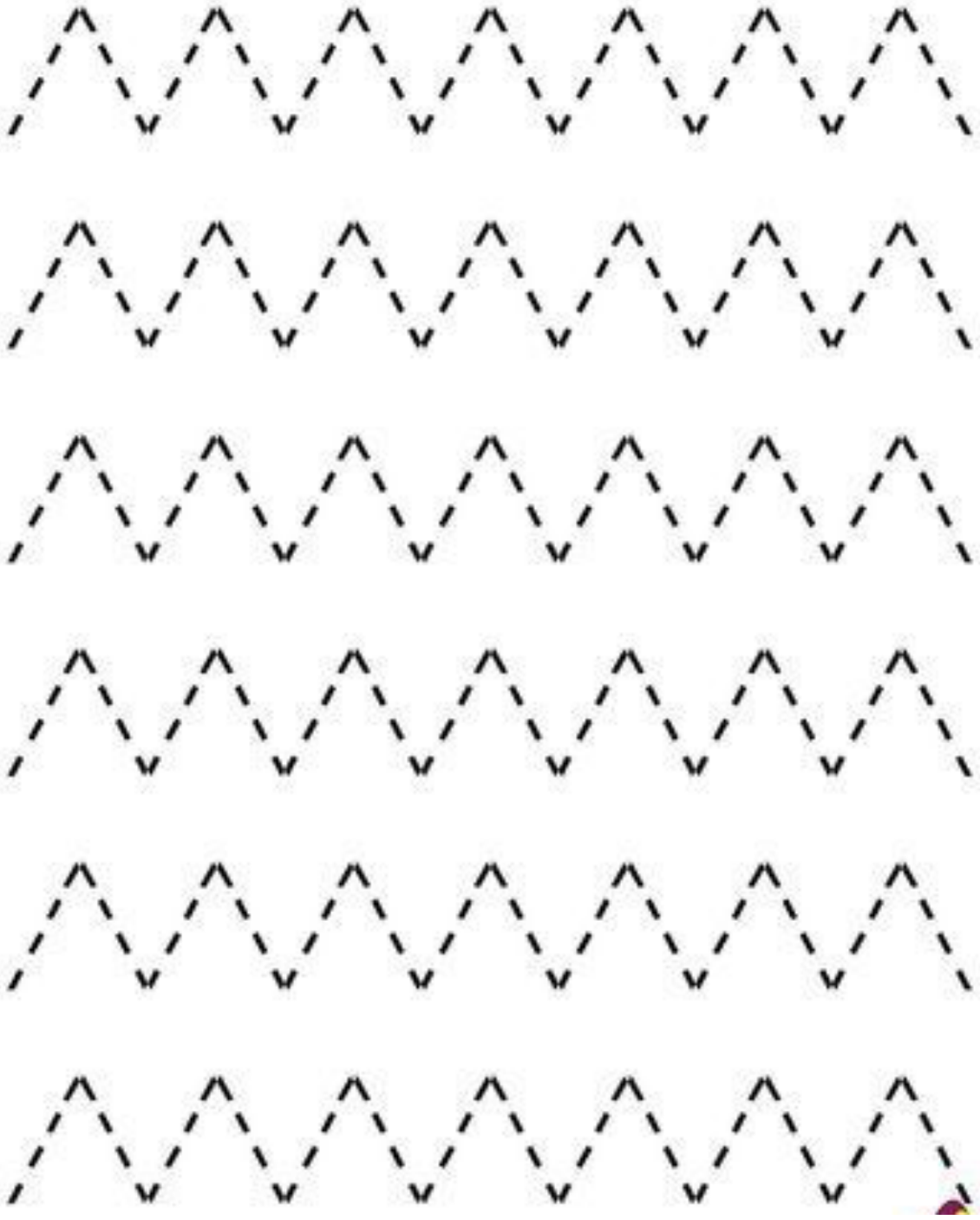

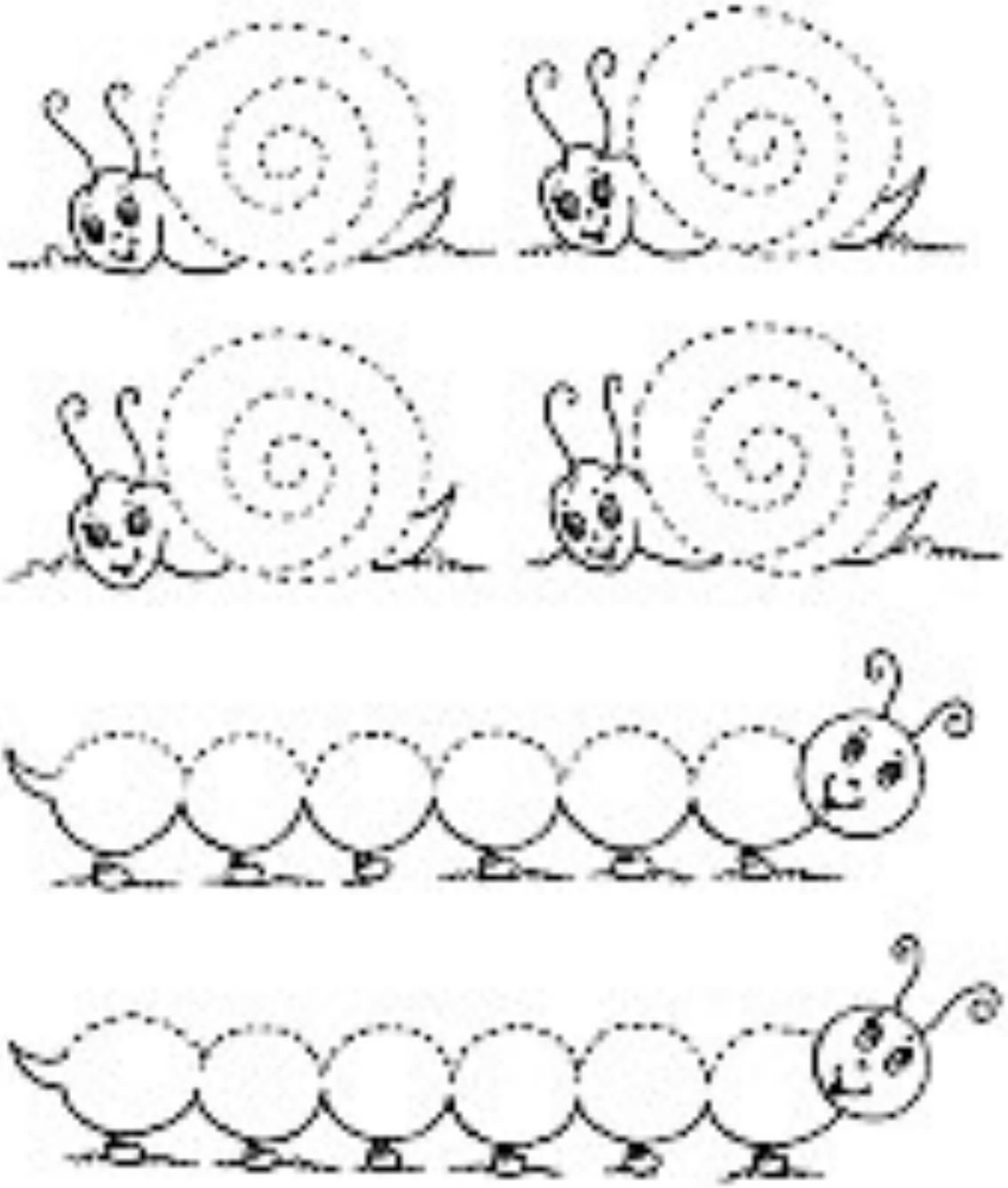

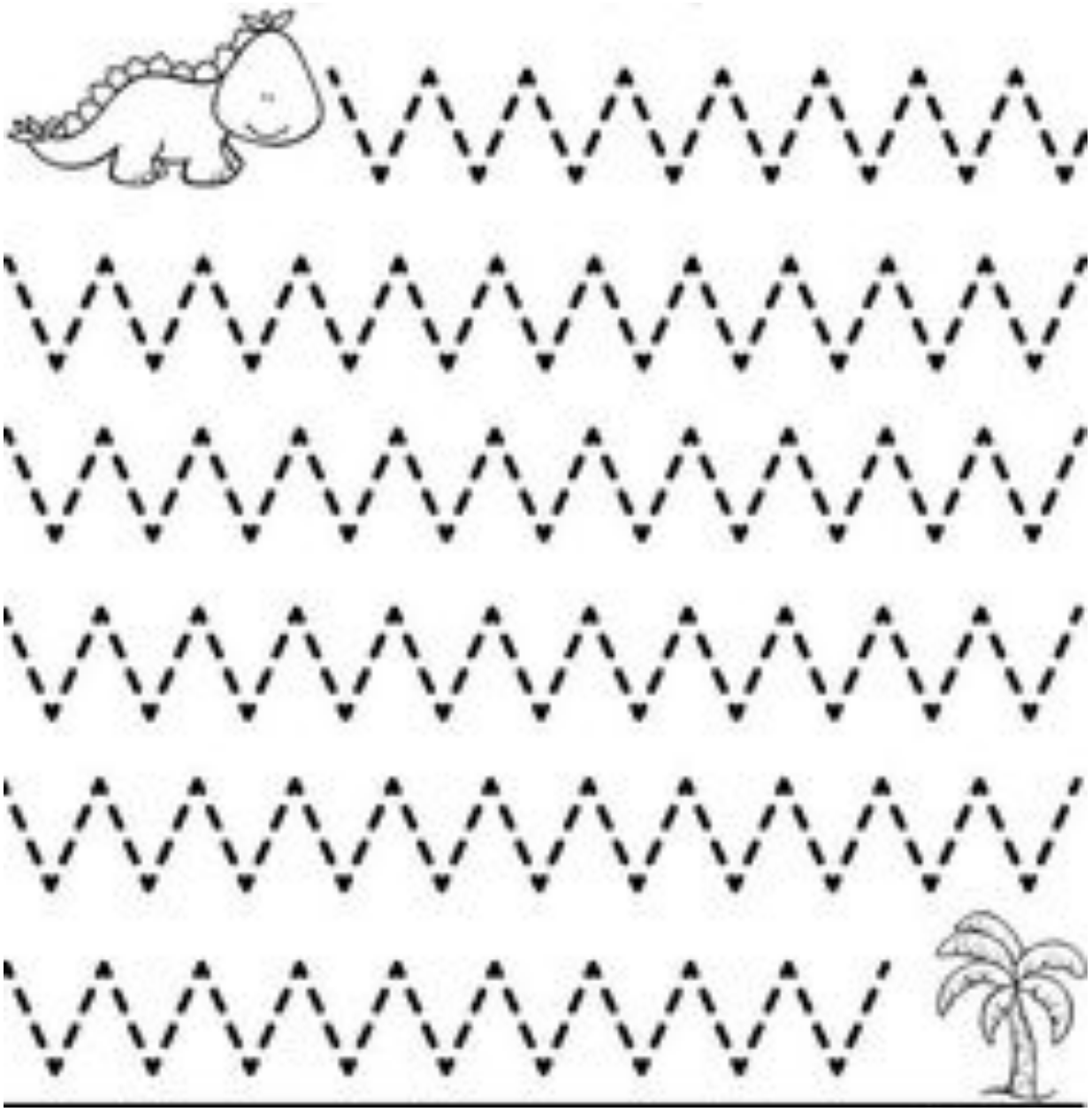

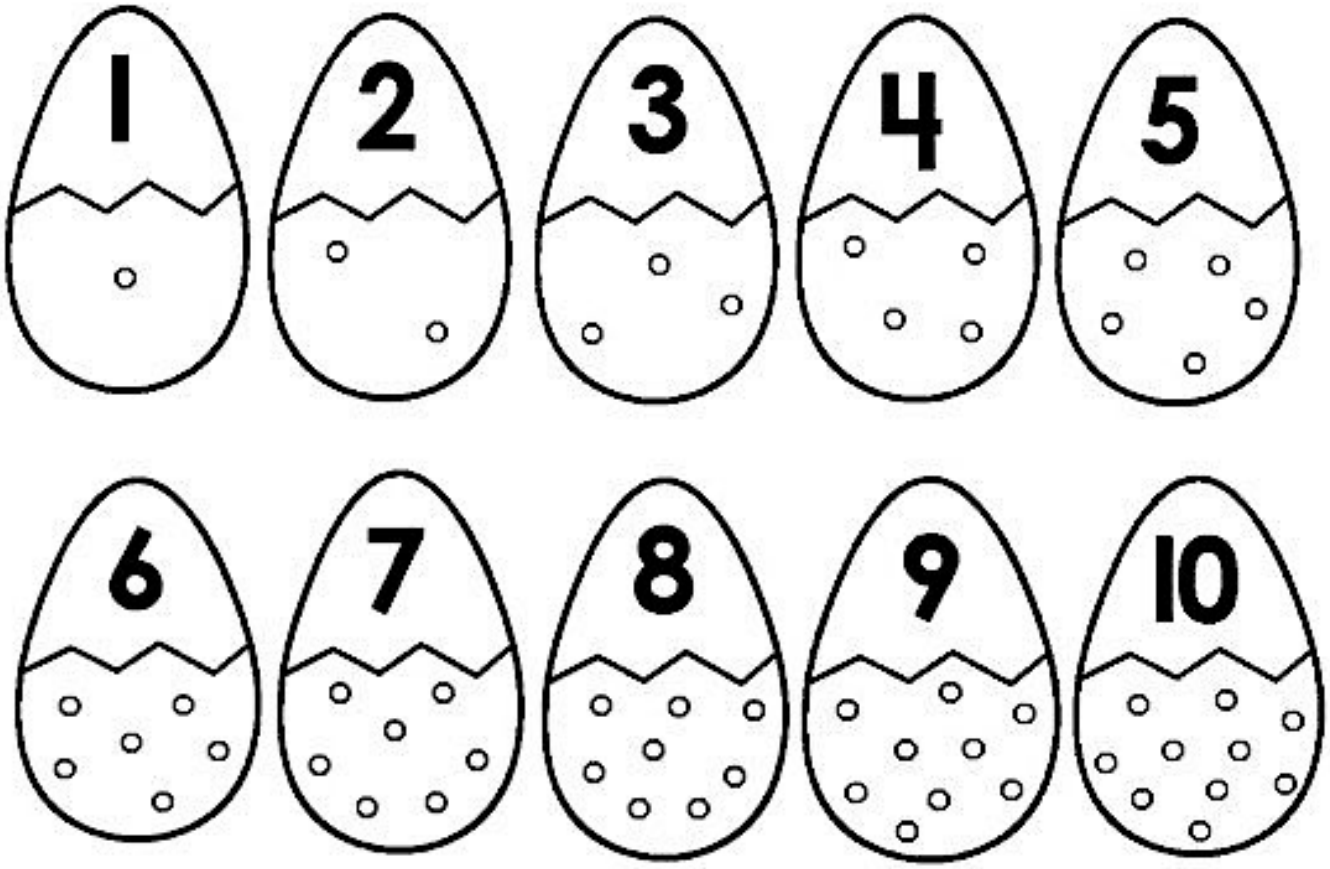
1
2
3
4
5
6
7
8
9
10

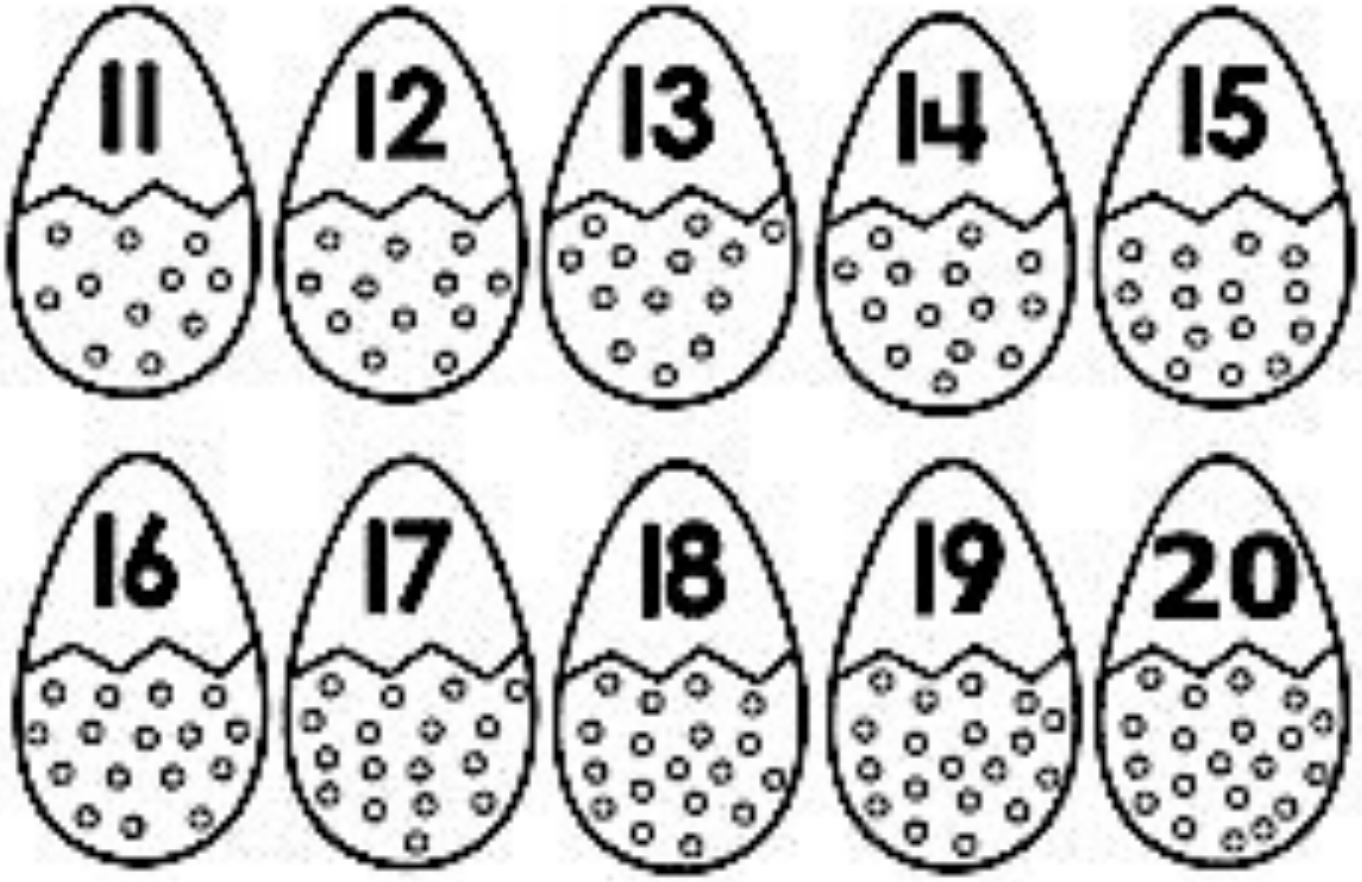
11
12
13
14
15
16
17
18
19
20

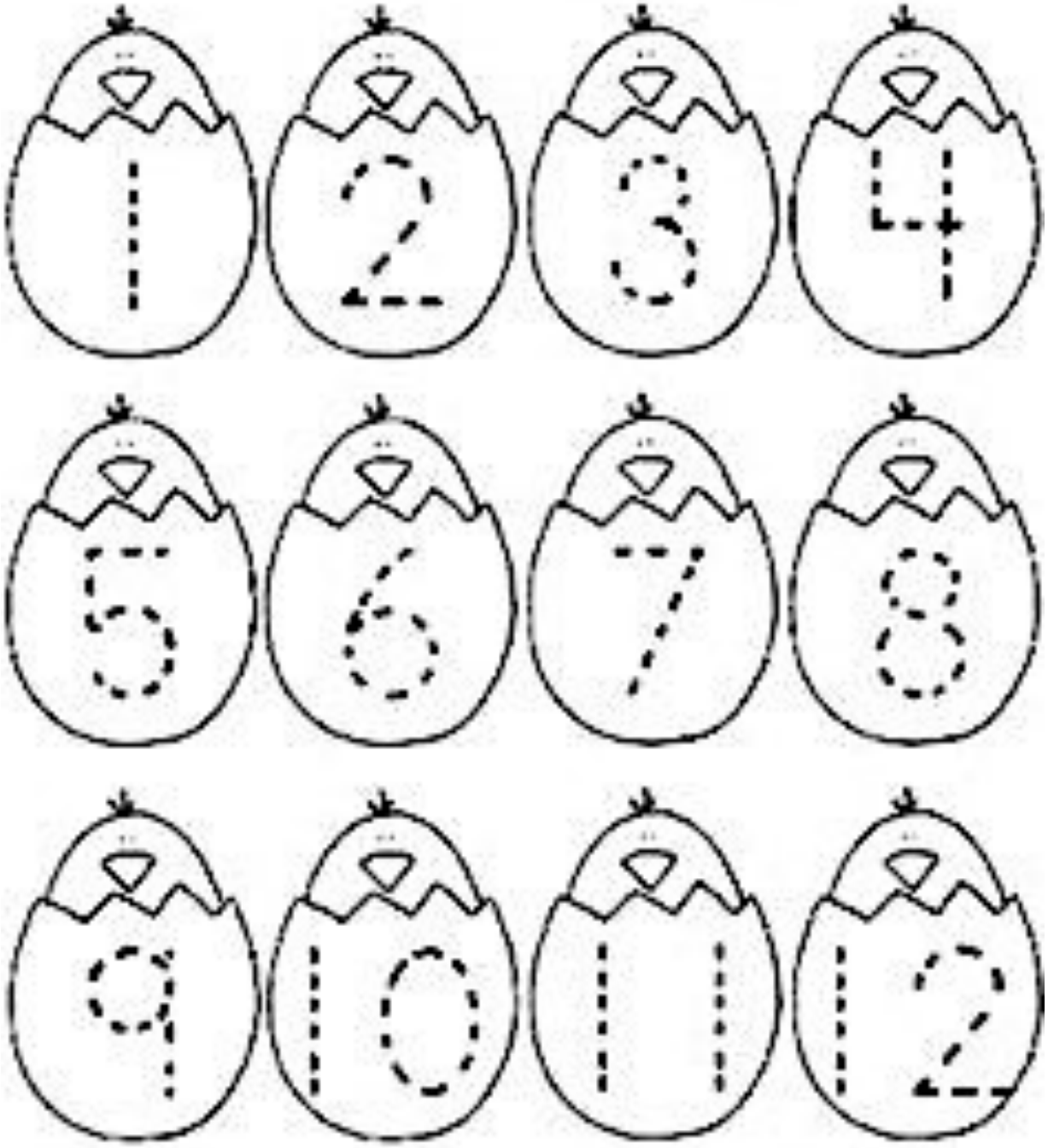
1
2
3
4
5
6
7
8
9
10
11
12

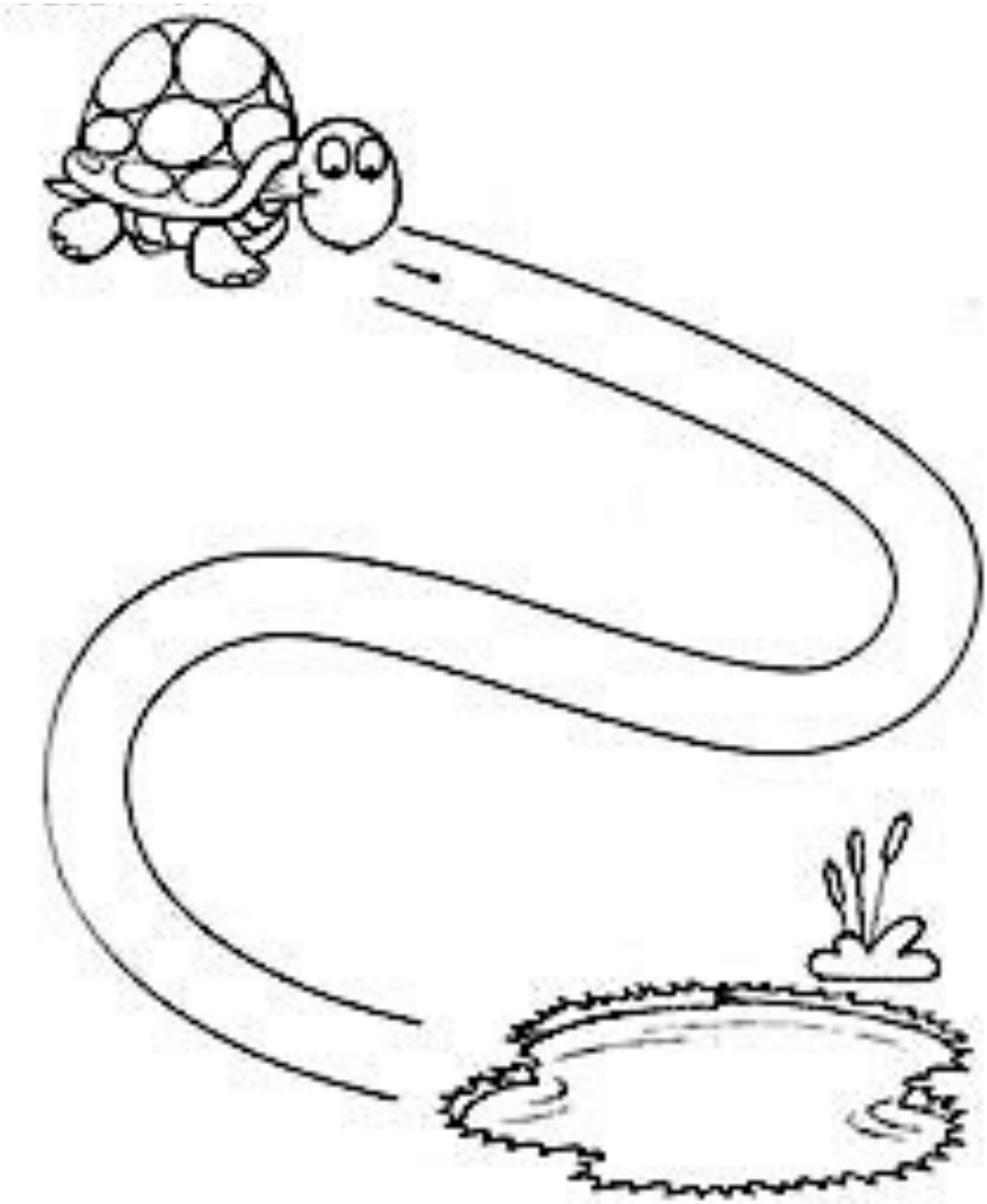

PRIMERO RECORRÉ EL CAMINO CON EL DEDO, LUEGO CON UN LÁPÌZ TRATANDO DE NO TOCAR LOS BORDES

1	2		4
	6		8
		11	
13			16
17		19	

14	12	3	9	18
20	15	5	10	7

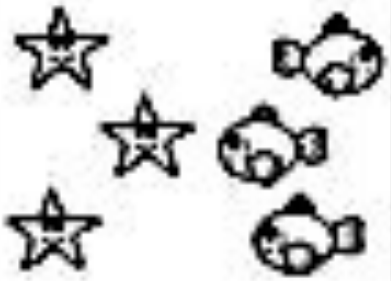 3 + 3= __	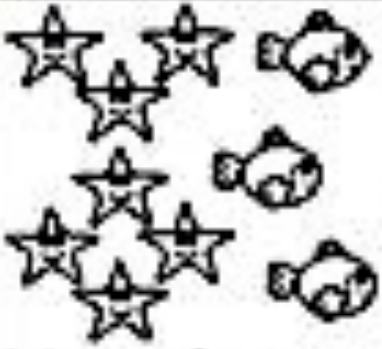 7 + 3= __	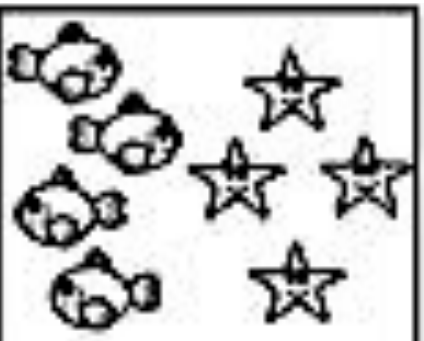 4 + 4= __
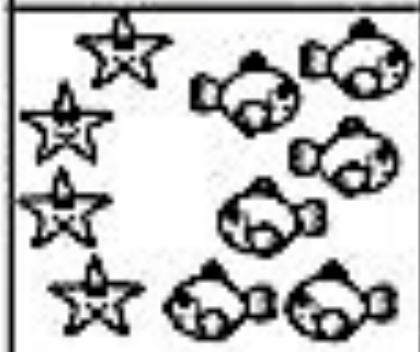 4 + 6= __	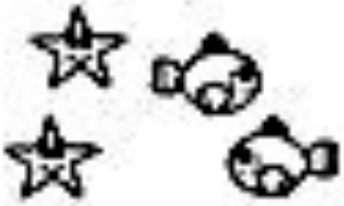 2 + 2= __	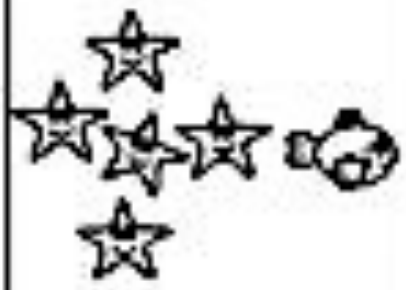 5 + 1= __
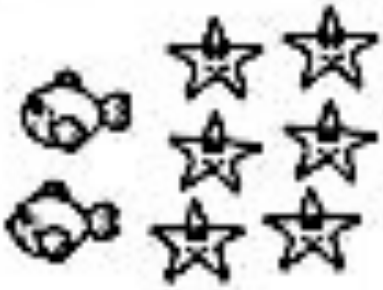 2 + 6= __	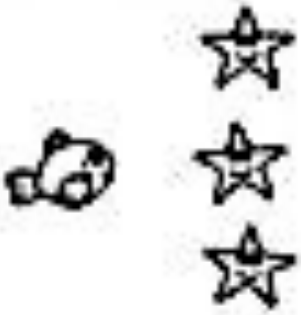 1 + 3= __	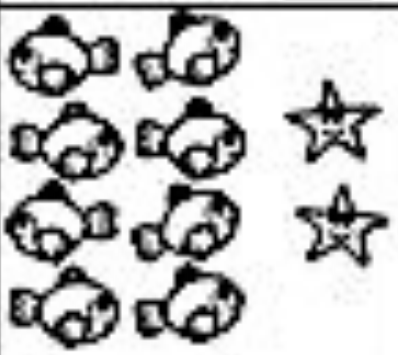 8 + 2= __