Cuento y marco el número correcto

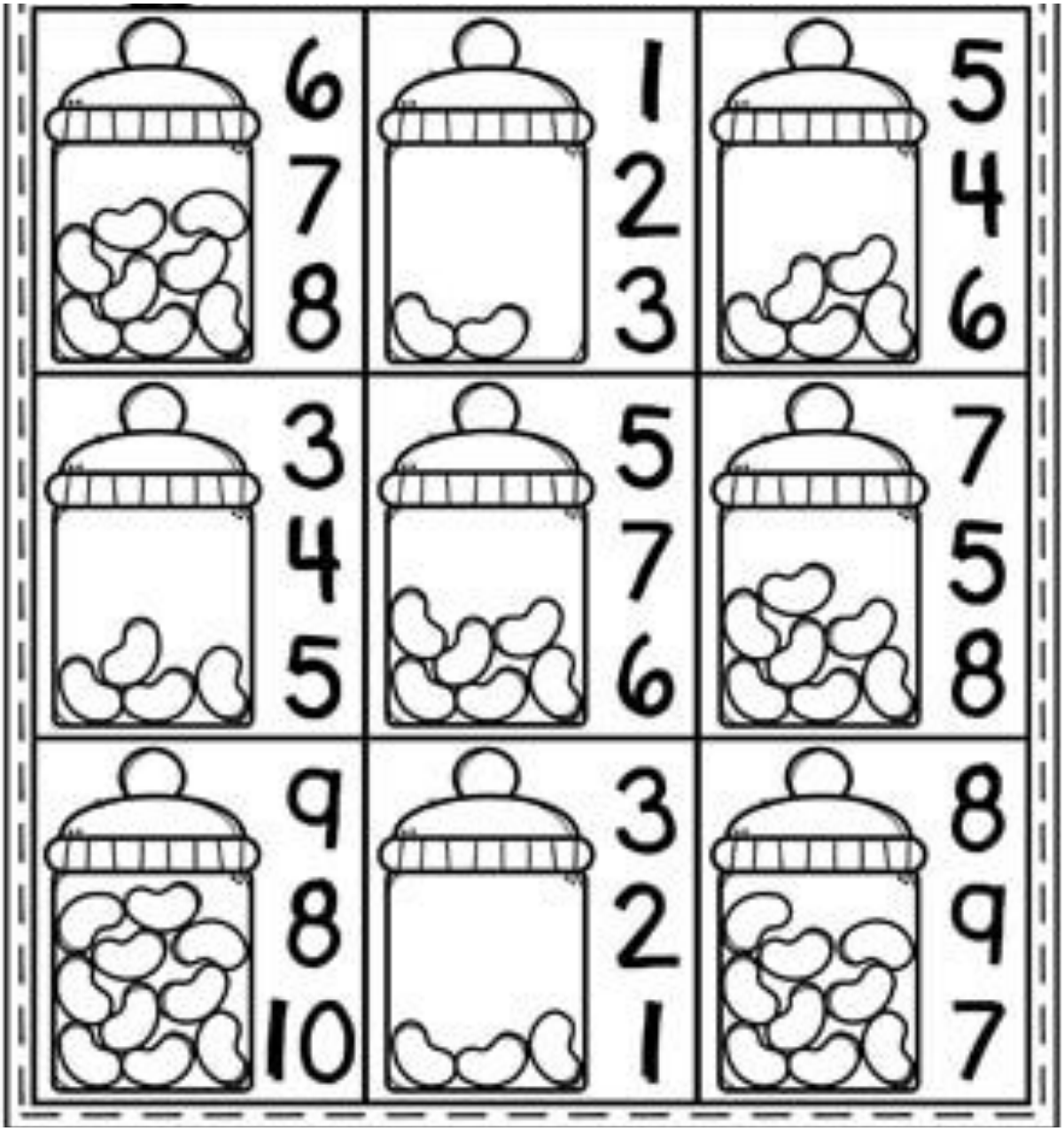

Tantos puntos como indique el número

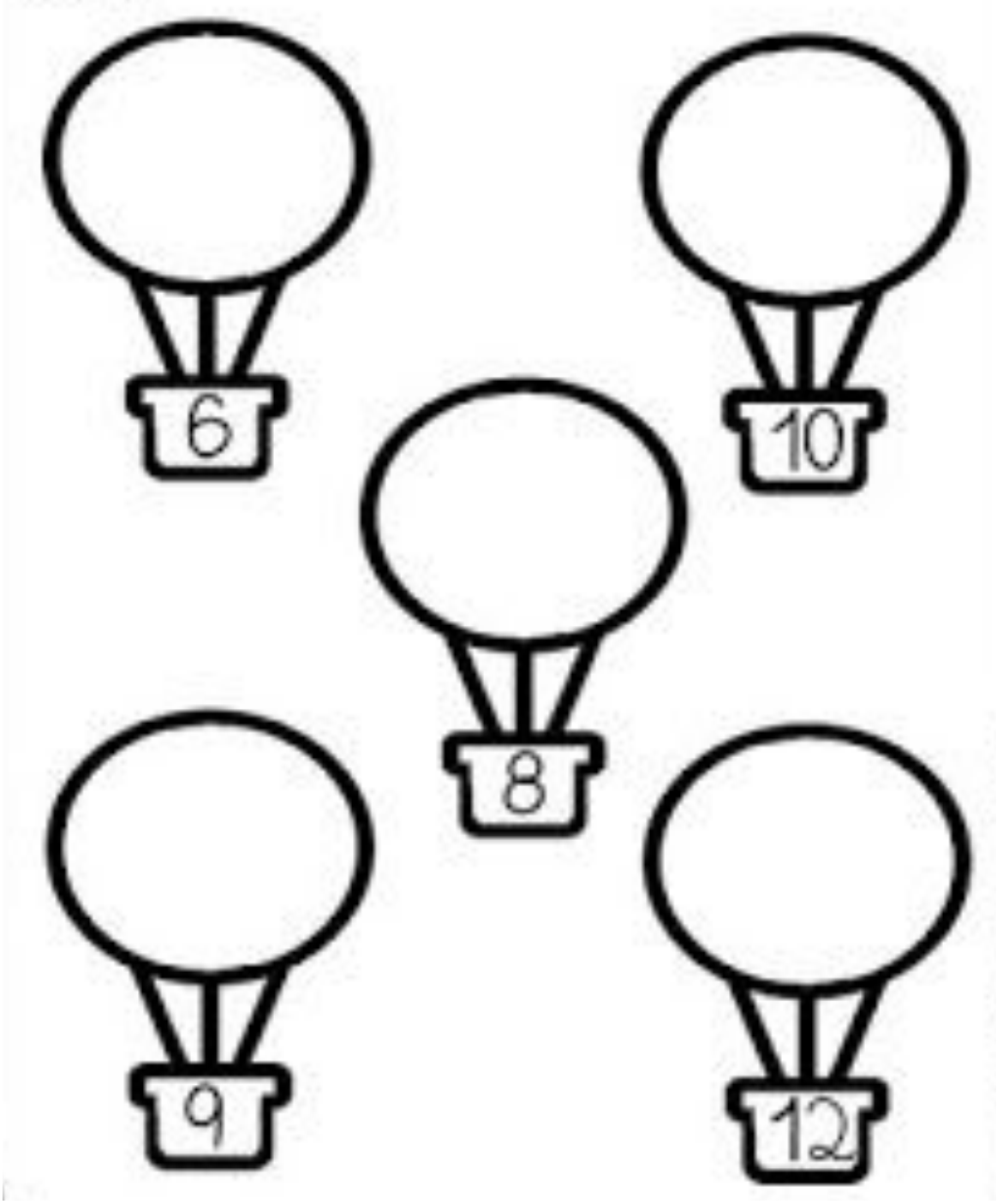

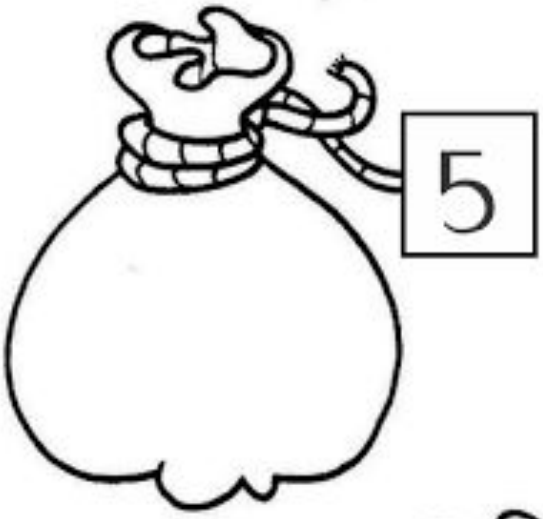
5

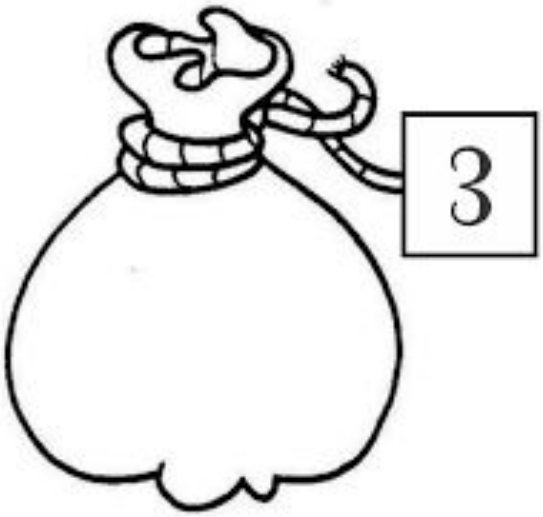
3

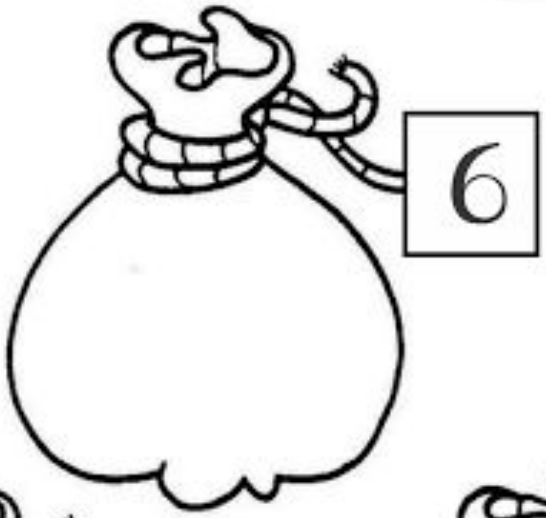
6

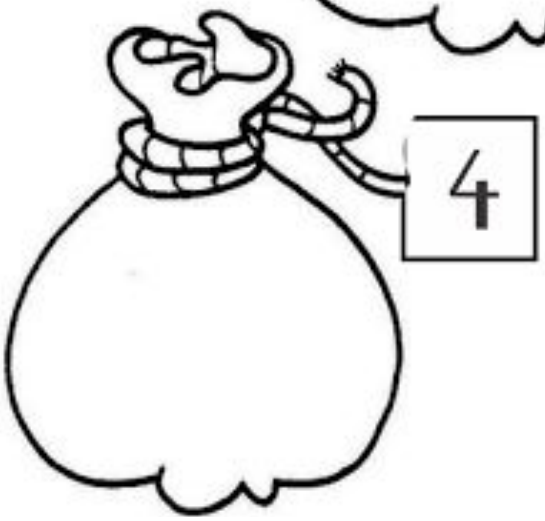
4

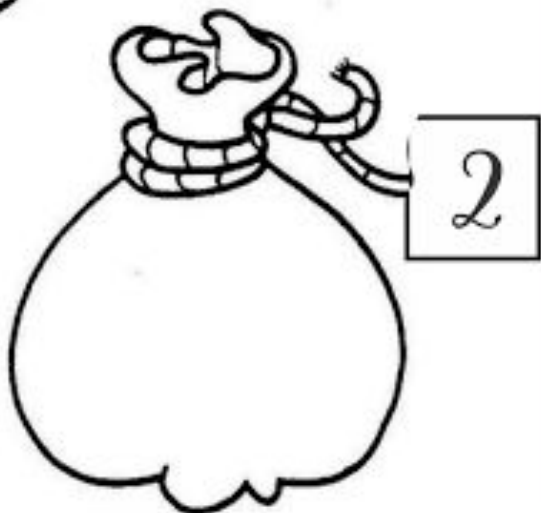
2

Cuento y uno con flechas

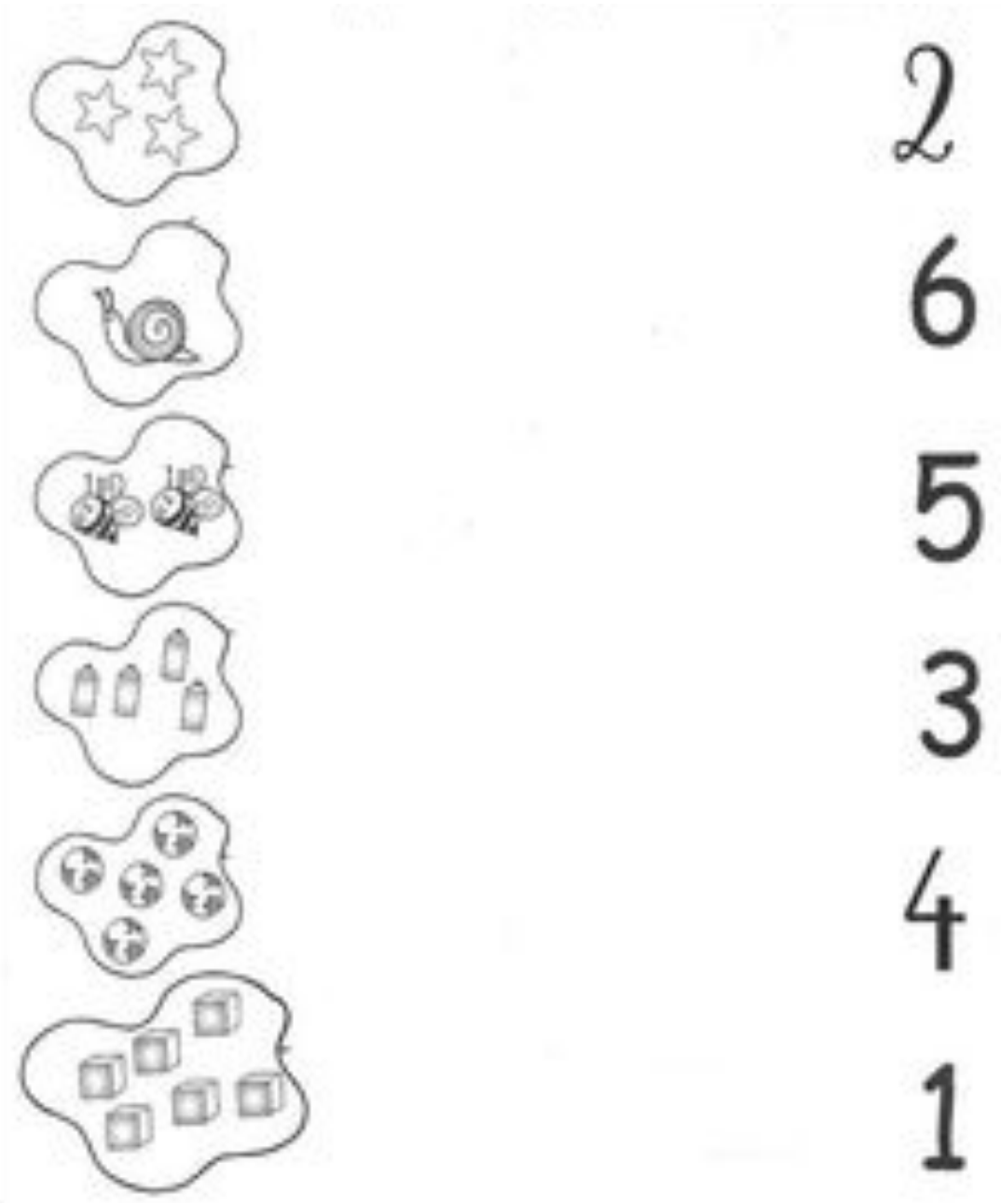

Cuento y pego el número correcto

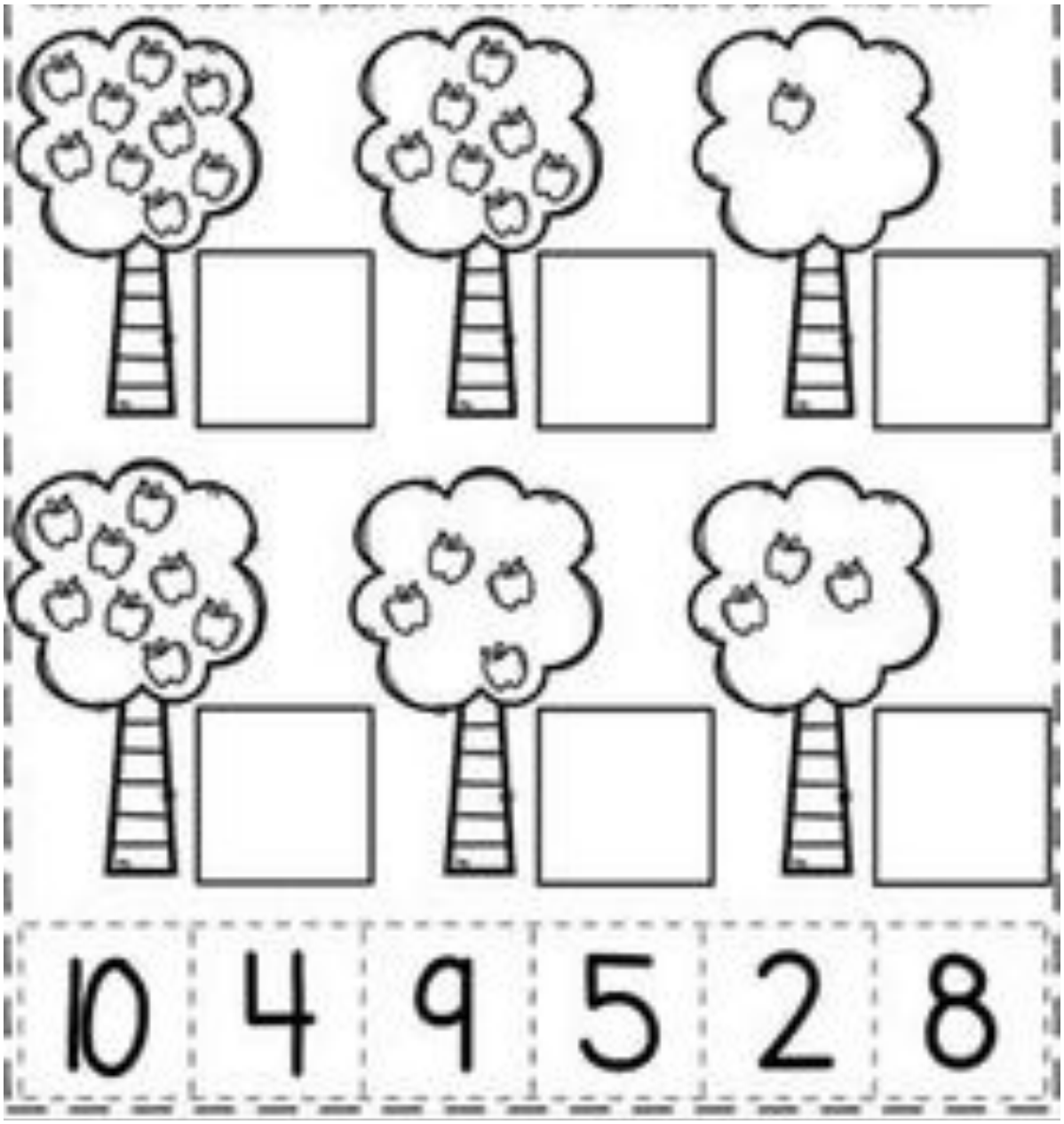

Ayudo al pirata a encontrar su isla

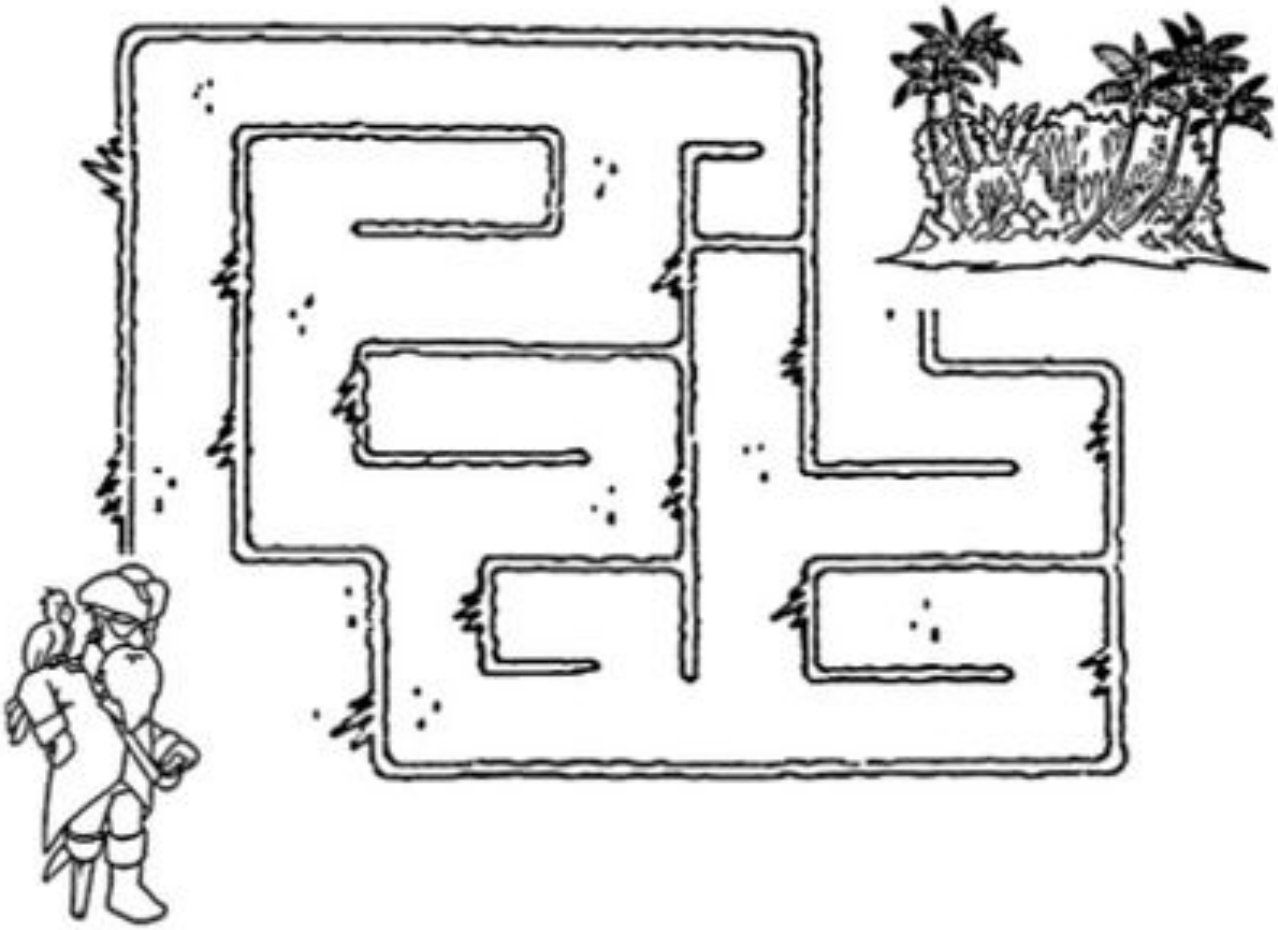

¿Cuántos hay de cada uno?

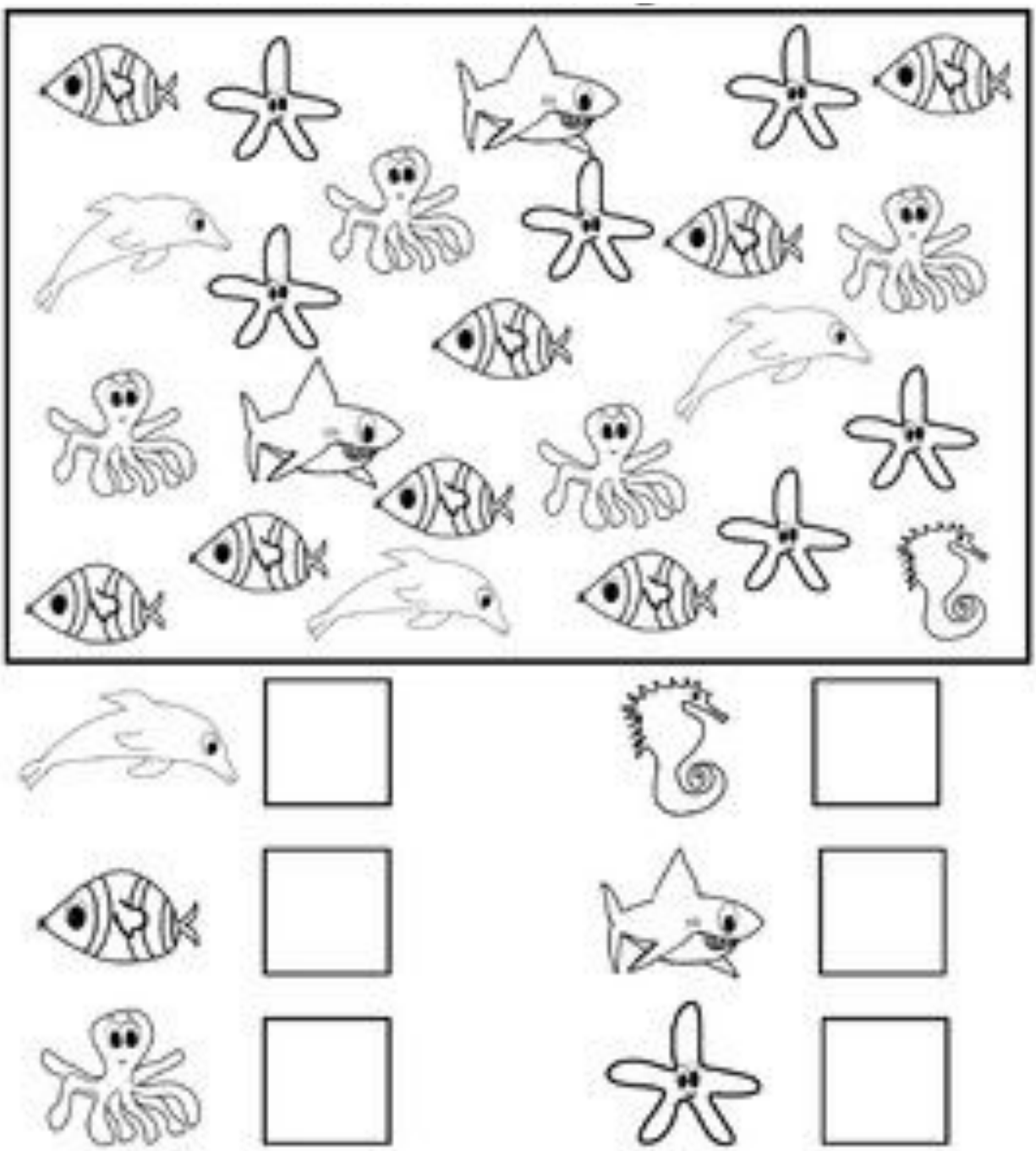

Recorto y pego donde corresponde

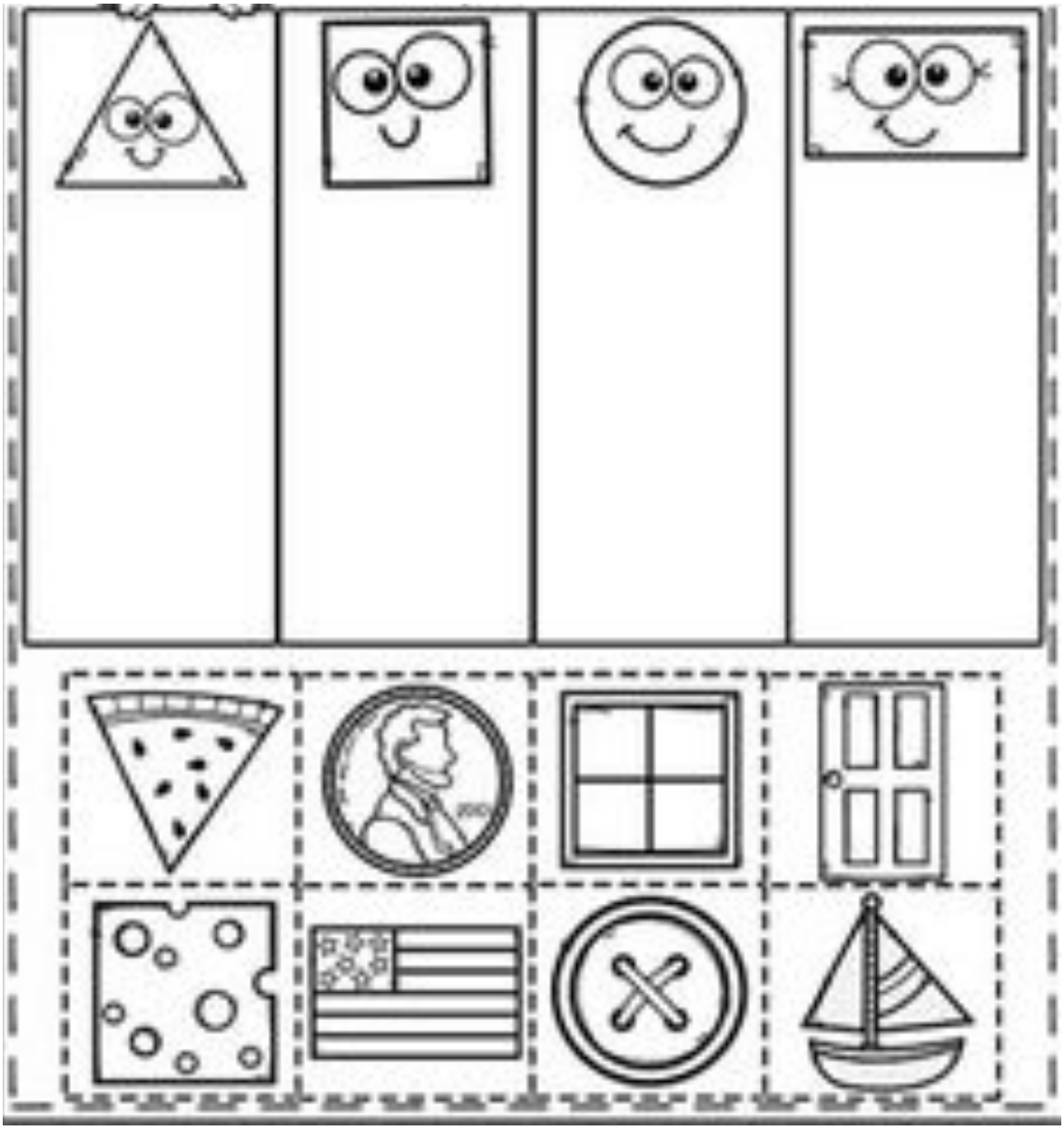